Visual Division

Name:

Use the shapes provided to answer the questions.

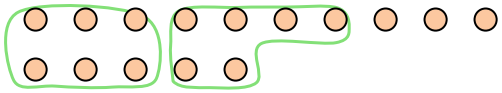

Ex) There are 15 shapes below. How many groups of 6 can you make with them? How many will you have left over?

1)

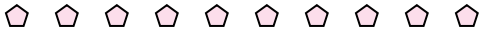

There are 10 shapes below. How many groups of 7 can you make with them? How many will you have left over?

2)

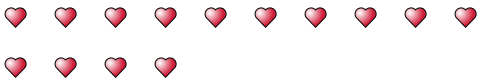

There are 14 shapes below. How many groups of 8 can you make with them? How many will you have left over?

3)

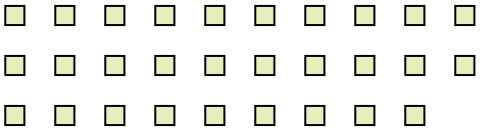

There are 29 shapes below. How many groups of 6 can you make with them? How many will you have left over?

4)

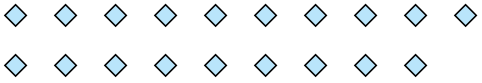

There are 19 shapes below. How many groups of 4 can you make with them? How many will you have left over?

5)

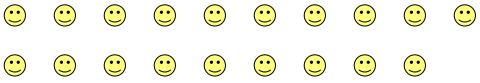

There are 19 shapes below. How many groups of 5 can you make with them? How many will you have left over?

6)

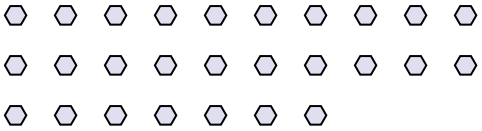

There are 27 shapes below. How many groups of 9 can you make with them? How many will you have left over?

7)

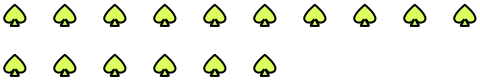

There are 16 shapes below. How many groups of 2 can you make with them? How many will you have left over?

8)

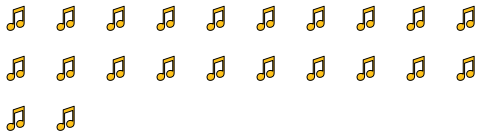

There are 22 shapes below. How many groups of 3 can you make with them? How many will you have left over?

9)

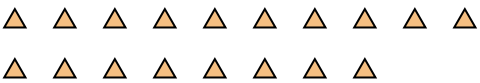

There are 18 shapes below. How many groups of 3 can you make with them? How many will you have left over?

Answers

Ex.	2	3
1.		
2.		
3.		
4.		
5.		
6.		
7.		
8.		
9.		

Visual Division

Name: **Answer Key**

Use the shapes provided to answer the questions.

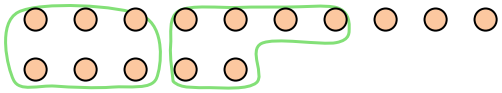

Ex) There are 15 shapes below. How many groups of 6 can you make with them? How many will you have left over?

1)

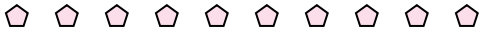

There are 10 shapes below. How many groups of 7 can you make with them? How many will you have left over?

2)

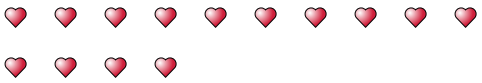

There are 14 shapes below. How many groups of 8 can you make with them? How many will you have left over?

3)

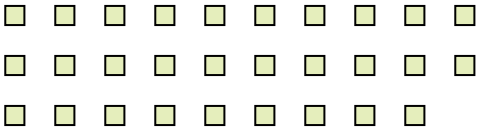

There are 29 shapes below. How many groups of 6 can you make with them? How many will you have left over?

4)

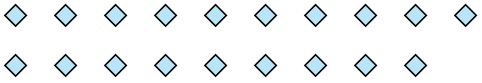

There are 19 shapes below. How many groups of 4 can you make with them? How many will you have left over?

5)

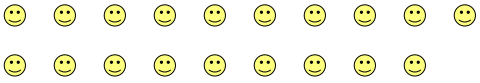

There are 19 shapes below. How many groups of 5 can you make with them? How many will you have left over?

6)

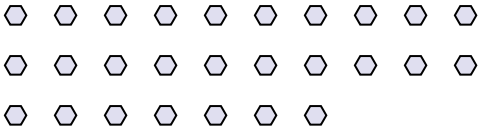

There are 27 shapes below. How many groups of 9 can you make with them? How many will you have left over?

7)

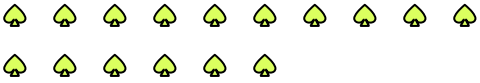

There are 16 shapes below. How many groups of 2 can you make with them? How many will you have left over?

8)

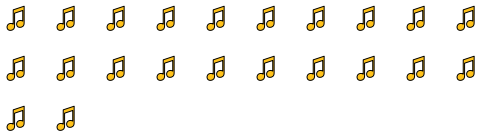

There are 22 shapes below. How many groups of 3 can you make with them? How many will you have left over?

9)

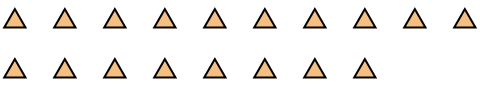

There are 18 shapes below. How many groups of 3 can you make with them? How many will you have left over?

Answers

Ex.	2	3
1.	1	3
2.	1	6
3.	4	5
4.	4	3
5.	3	4
6.	3	0
7.	8	0
8.	7	1
9.	6	0